printable & digital

5th Grade Geometry 2D Figures Task Cards

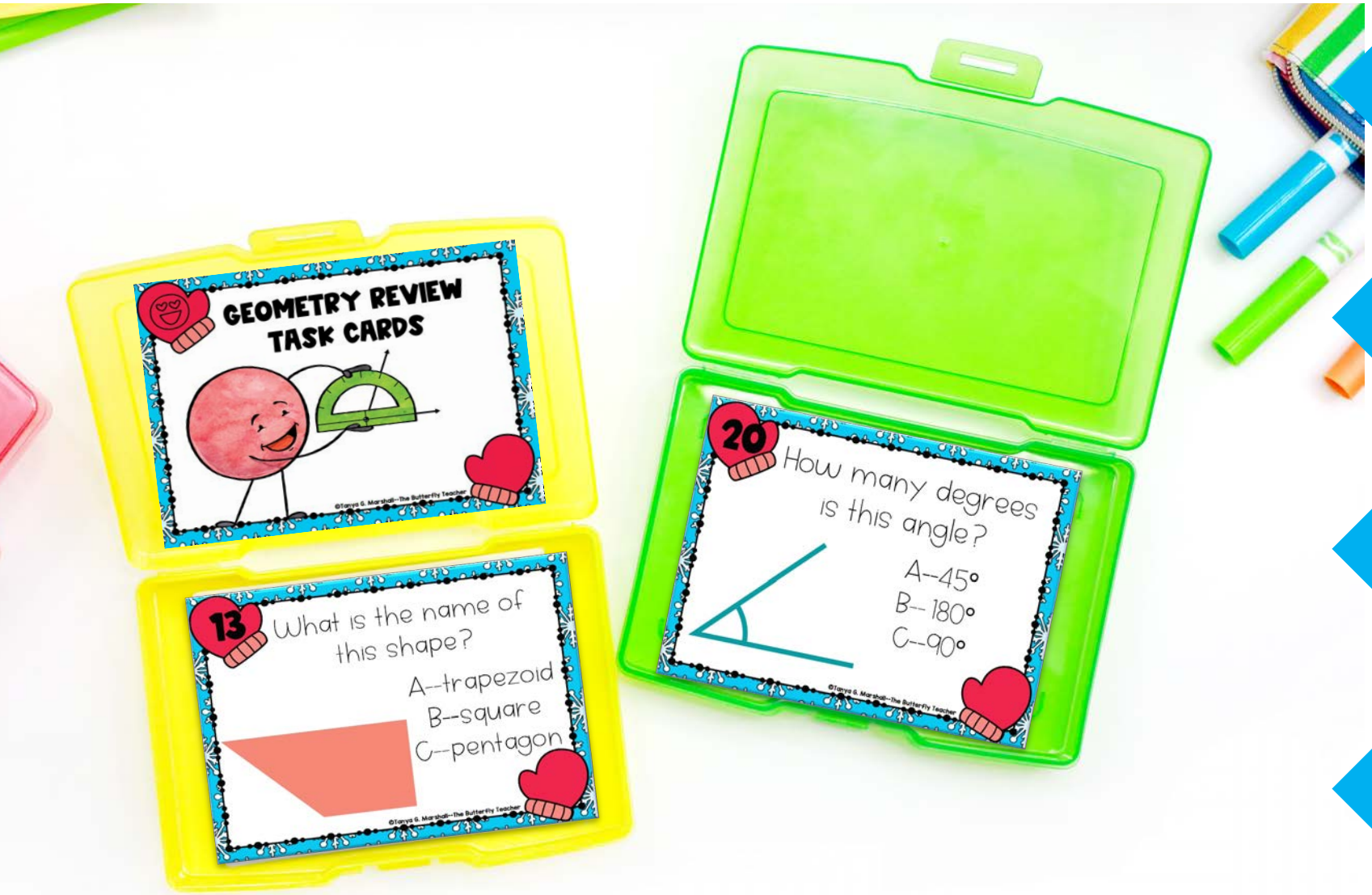

Designed for geometry review

Standards-Aligned

21 Total Task Cards

Shapes and Angles

©Tanya G. Marshall--The Butterfly Teacher

printable & digital

5th Grade Geometry 2D Figures Task Cards

Do you have 5th graders still fuzzy on the details about shapes & angles?

These review task cards cover several geometry concepts to help your students improve.

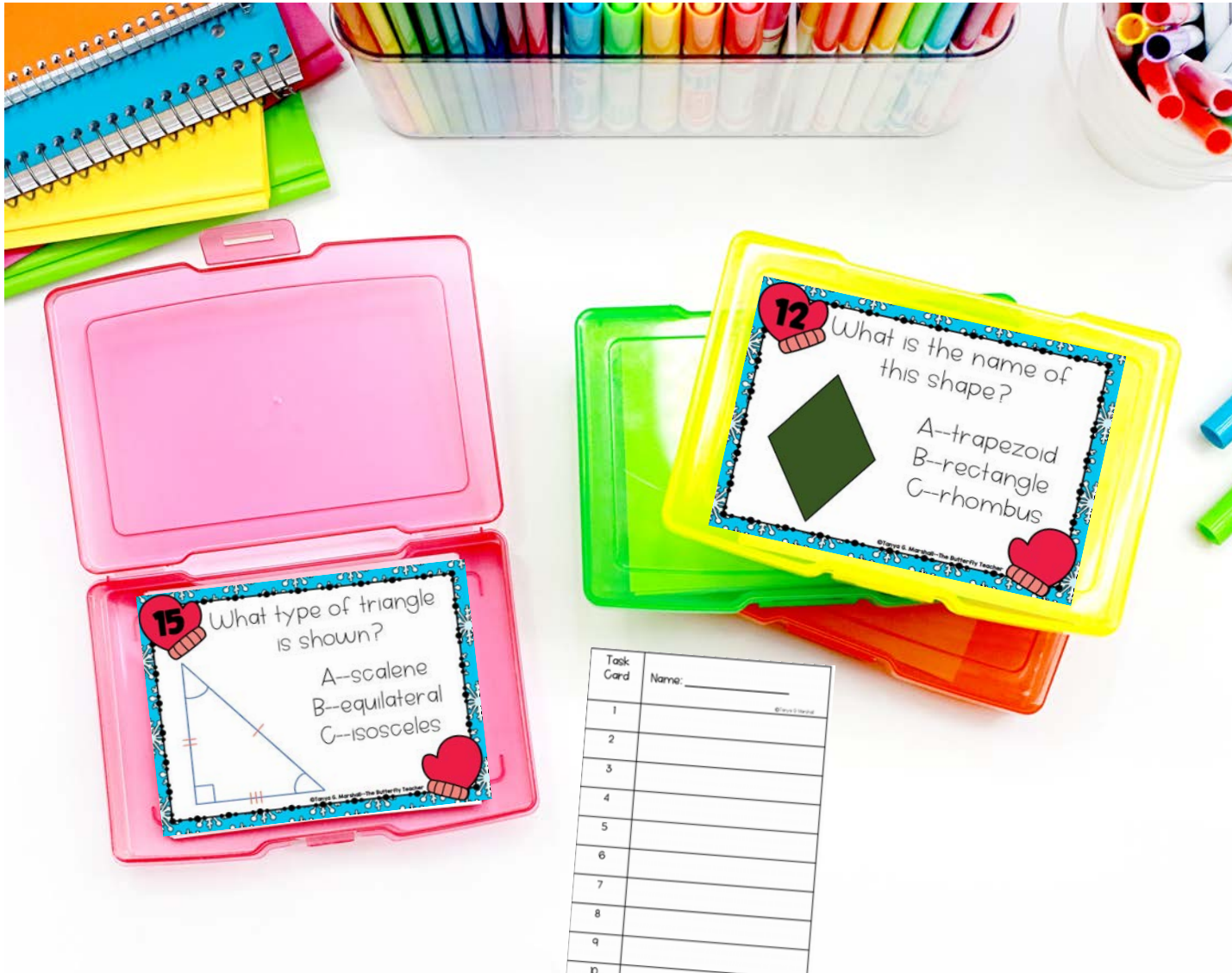

©Tanya G. Marshall--The Butterfly Teacher

printable & digital

5th Grade Geometry 2D Figures Task Cards

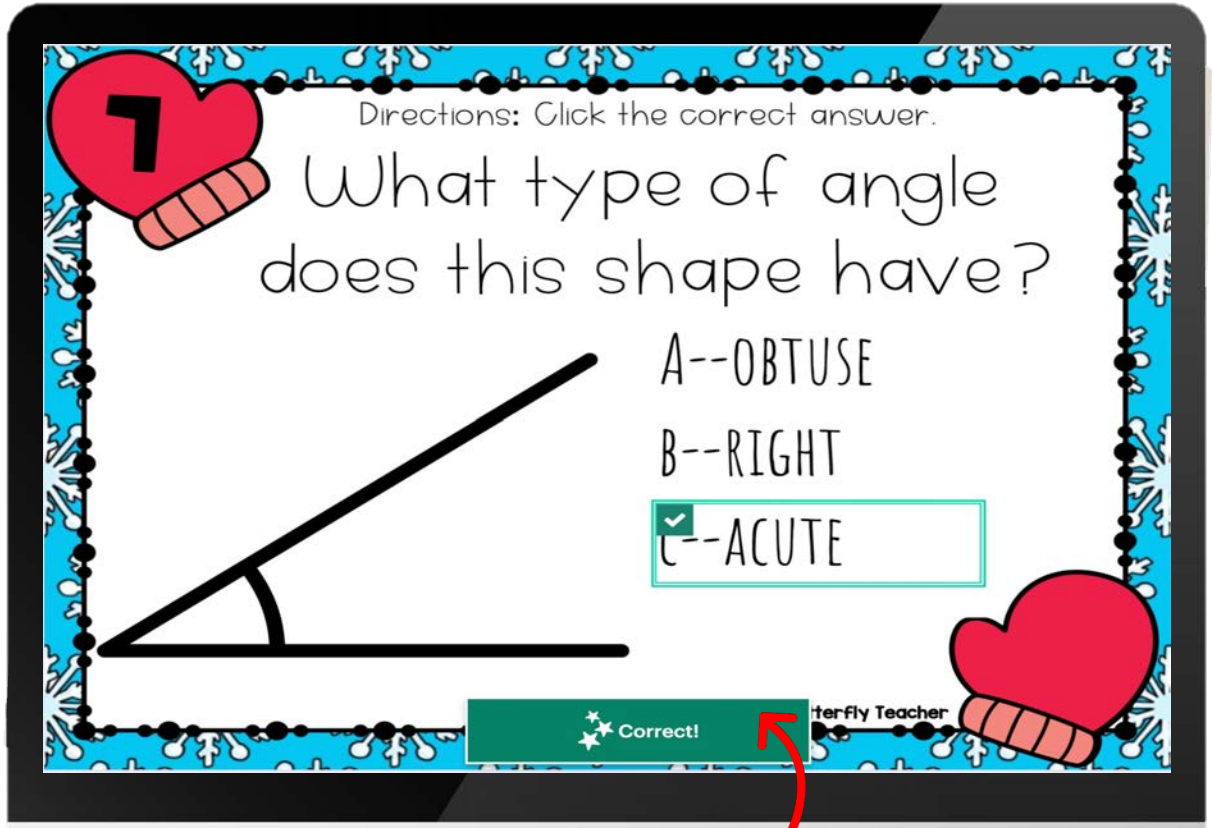

(Easel version is self-checking!)

Students are challenged on the names of shapes and angles. PLUS, students review degrees of different angles.

Google Slides

Easel Activity

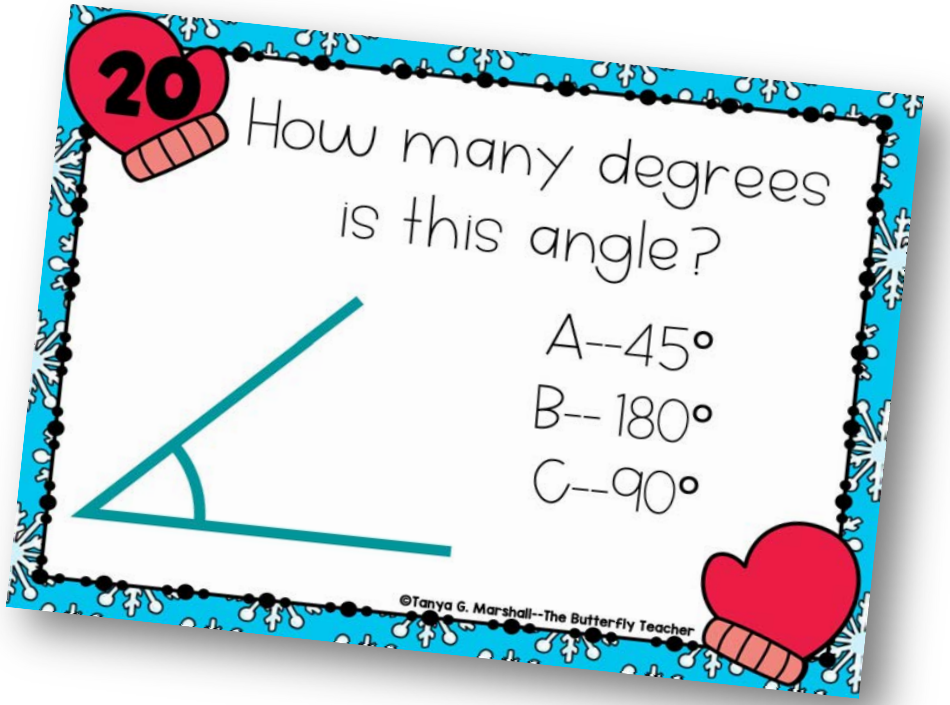

©Tanya G. Marshall--The Butterfly Teacher

printable & digital

5th Grade Geometry 2D Figures Task Cards

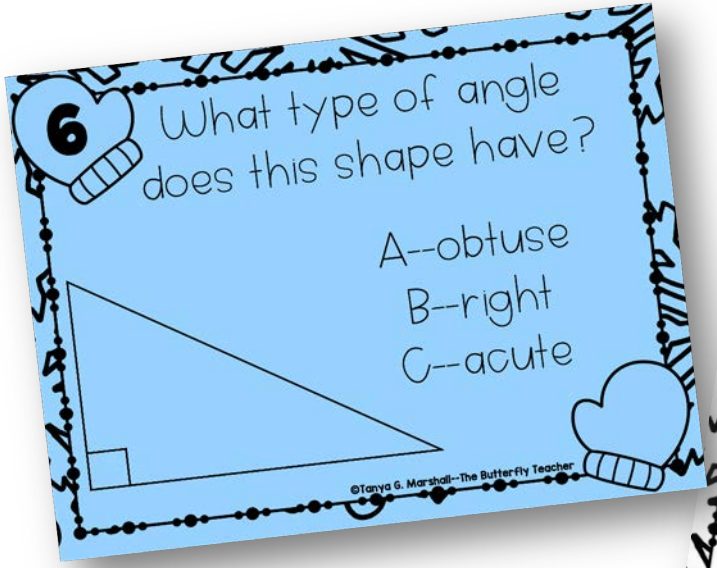

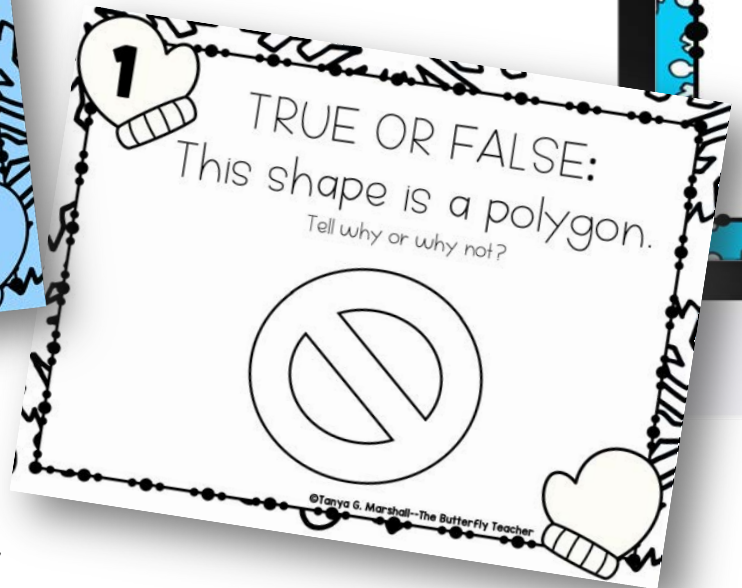

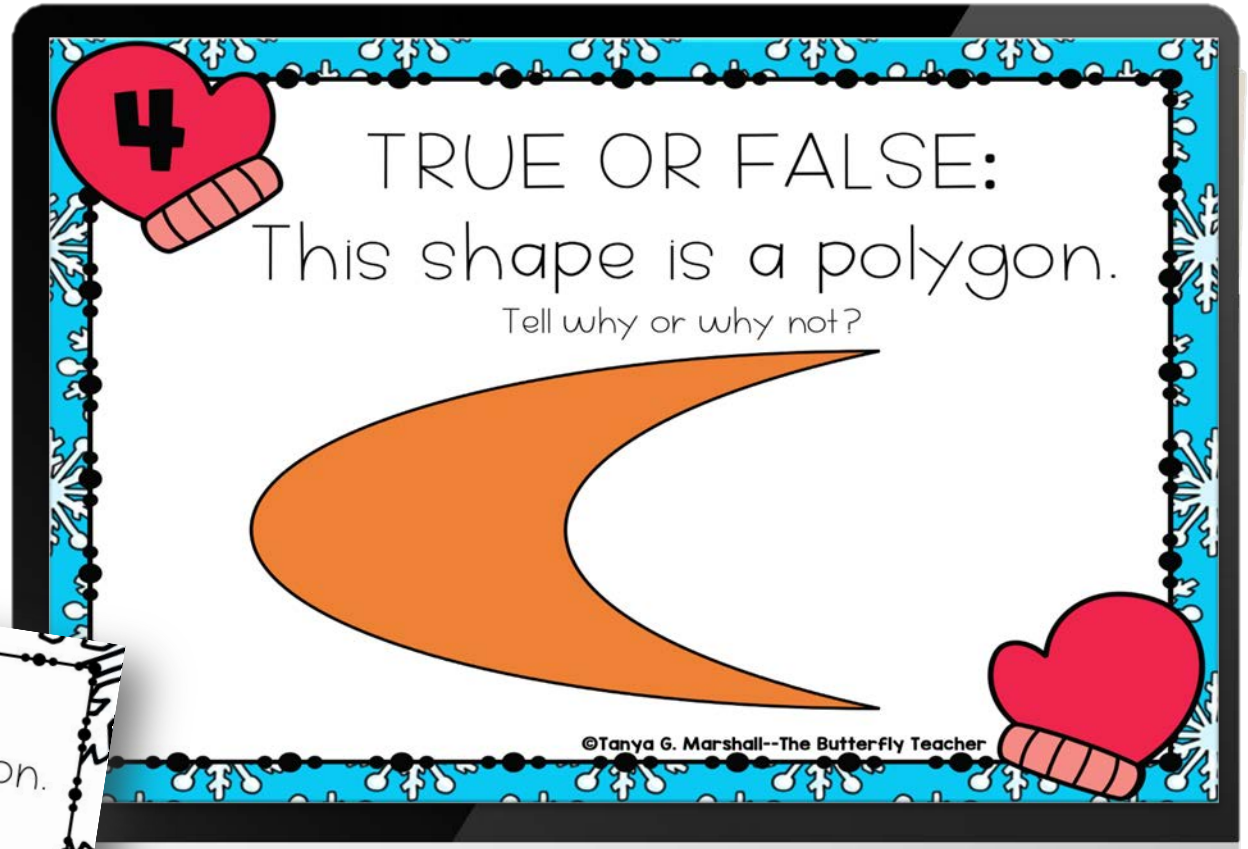

The black and white copies look great whether printed on colored paper or not!

This resource is NOT editable.

©Tanya G. Marshall--The Butterfly Teacher

printable & digital

5th Grade Geometry 2D Figures Task Cards

Answer keys, response sheet and SCOOT template also included!

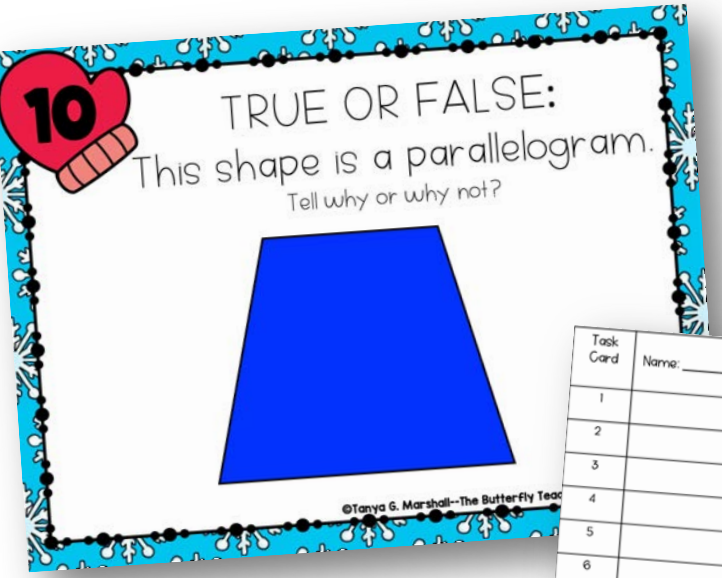

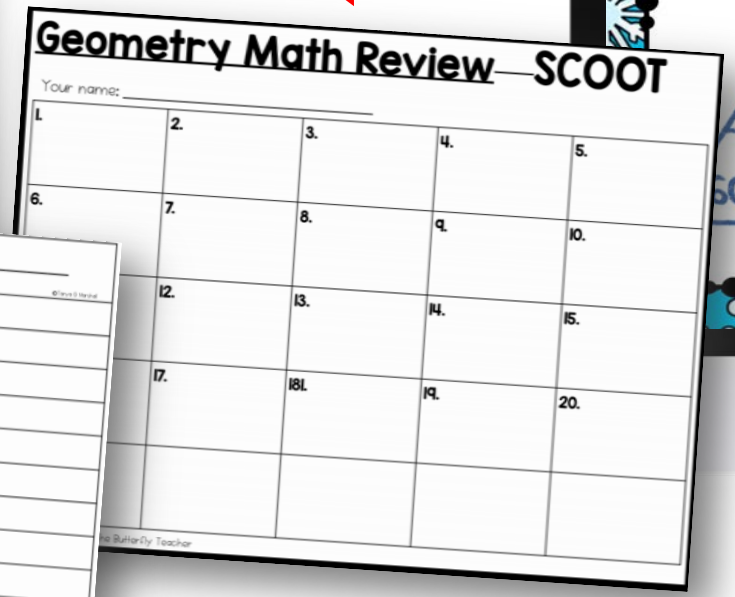

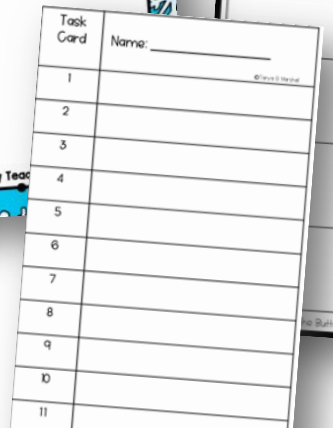

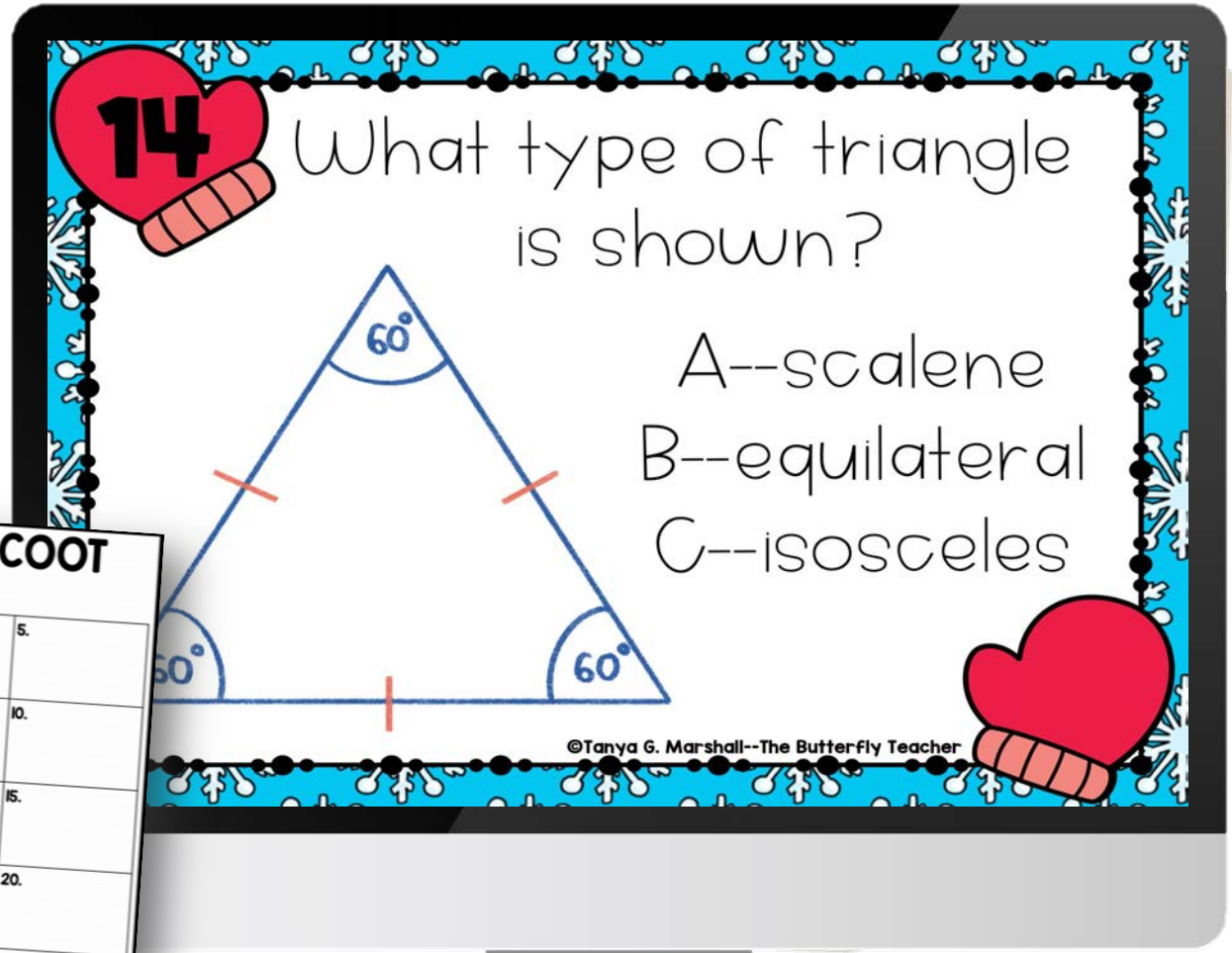

©Tanya G. Marshall--The Butterfly Teacher

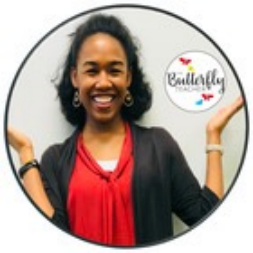

Thanks for your interest in this resource.

Who Doesn't LOVE Freebies!?

Please consider following me on Teachers Pay Teachers to get first-dibs on FREEBIES and discounted bundles!

Follow HERE

Get MORE on this Skill

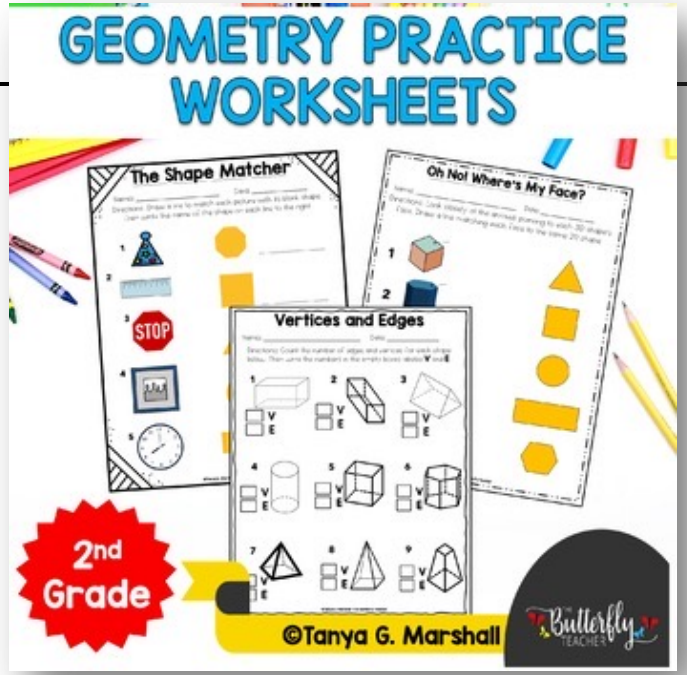

I have a set of Geometry worksheets aligned to 2nd grade math standards. Although these are for 2nd graders, some older students need even more intervention practice with the basics of geometry.

If you have students who fit this description, pairing these worksheets with the Geometry review task cards will help them improve.