Task Cards

What's For Dinner?

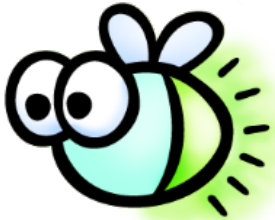

Food Chains
Food Webs
Omnivores, Herbivores, Carnivores
Predators and Prey

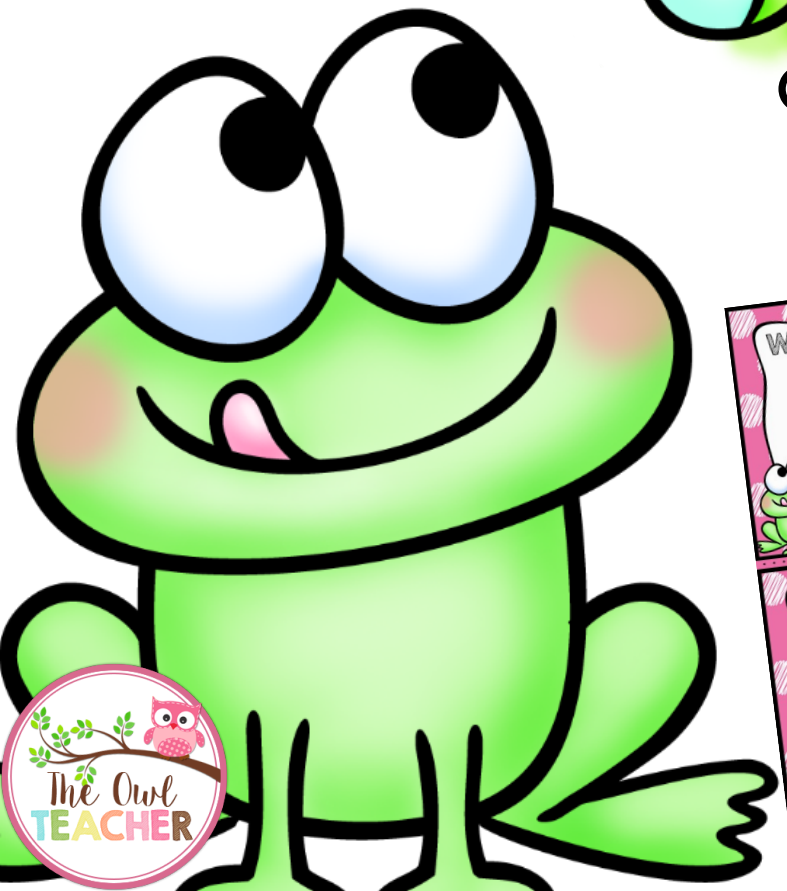

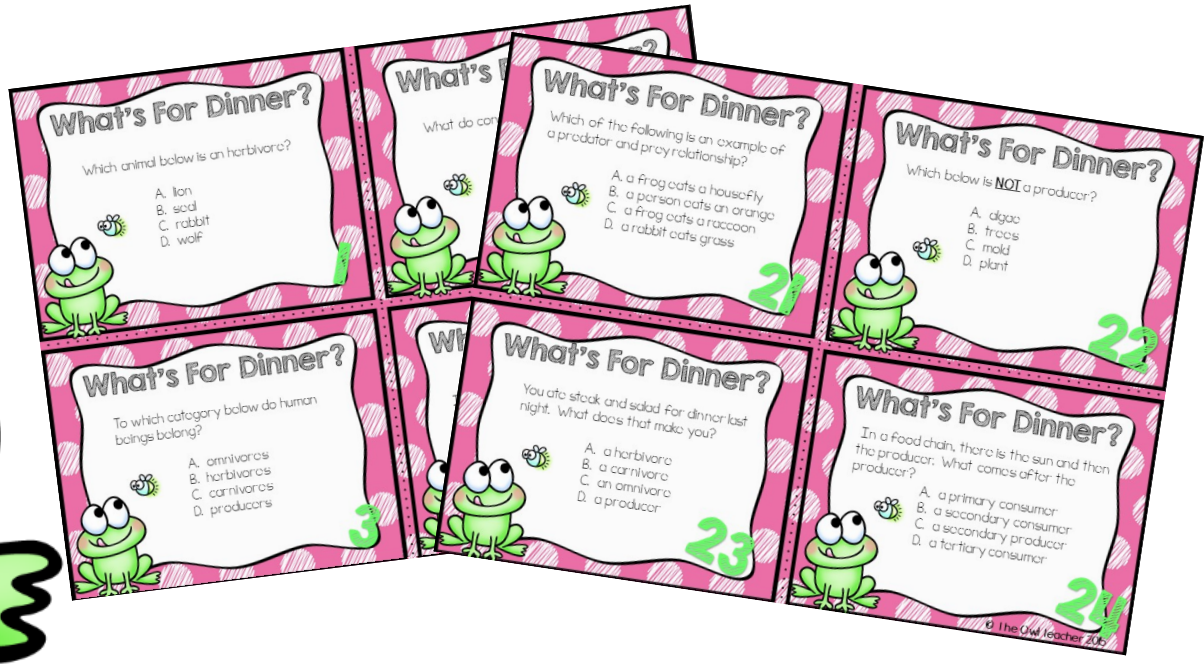

The Owl TEACHER

Teacher's Page

These task cards are a great way to review food chain concepts with students. These can be used in a center, as a whole class "Scoot" activity, as draw a card for reviewing, an activating strategy for lessons, or as a fun activity for early finishers. I have included a student recording sheet, along with an answer key.

The following concepts are reviewed through these task cards:

Food Chains -- purpose and parts
Food webs
Producers
Consumers -- primary, secondary, and tertiary
Decomposers
Energy flow
Application of the food chain
Predator
Prey
Omnivores
Carnivores
Herbivores

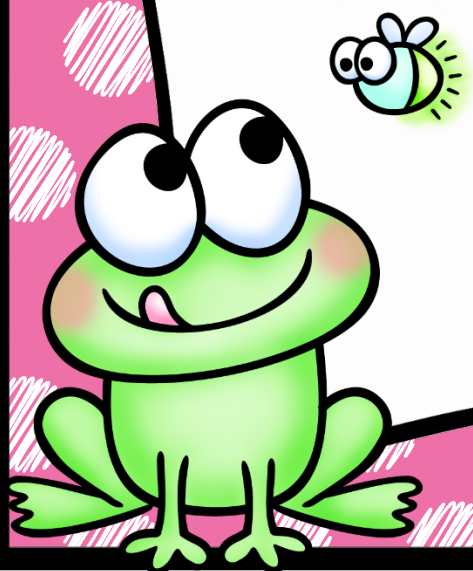

© The Owl Teacher 2015

What's For Dinner?

Which animal below is an herbivore?

A. lion
B. seal
C. rabbit
D. wolf

1

What's For Dinner?

What do consumers eat?

A. plants and animals
B. they make their own food
C. they do not eat plants or animals

2

What's For Dinner?

To which category below do human beings belong?

A. omnivores
B. herbivores
C. carnivores
D. producers

3

What's For Dinner?

Bird ← Grasshopper ←Grass

In the diagram above, the grass is:

A. food for the grasshopper
B. a consumer
C. not eaten
D. food for the bird

4

PREVIEW

© The Owl Teacher 2015

What's For Dinner?

A food chain describes:

A. how animals travel in a community
B. how energy travels in a community
C. which foods are healthy
D. which foods are not eaten

13

What's For Dinner?

A predator is an animal that…

A. is killed and eaten by other animals
B. kills other animals
C. only eats plants
D. is not in a food chain

14

What's For Dinner?

Which below is NOT an accurate food chain?

A. algae → fish → squid → orca
B. grass → zebra → hyena → lion
C. flowering plant → insect → bird → fox
D. seed → mouse → fox → snake

16

What's For Dinner?

Which below is a example of decomposition?

A. a person
B. a peanut
C. mold
D. a tree

15

PREVIEW

© The Owl Teacher 2015

What's For Dinner?

All parts of a food chain are important, but which part is <u>most important</u>?

A. the producer
B. the primary consumer
C. the secondary consumer
D. none of the above

25

What's For Dinner?

Why are decomposers important?

A. they break down dead animals and replace nutrients in the soil
B. they provide energy to consumers
C. they make their own food
D. they collect sunlight

26

What's For Dinner?

Why do consumers need producers?

A. to stay healthy
B. to collect sunlight
C. to provide them energy
D. they don't need producers

27

What's For Dinner?

A spider eats flies regularly. Which is the prey in this example?

A. the spider
B. the fly
C. neither
D. them both

28

© The Owl Teacher 2015

PREVIEW